SUMAS Y RESTAS

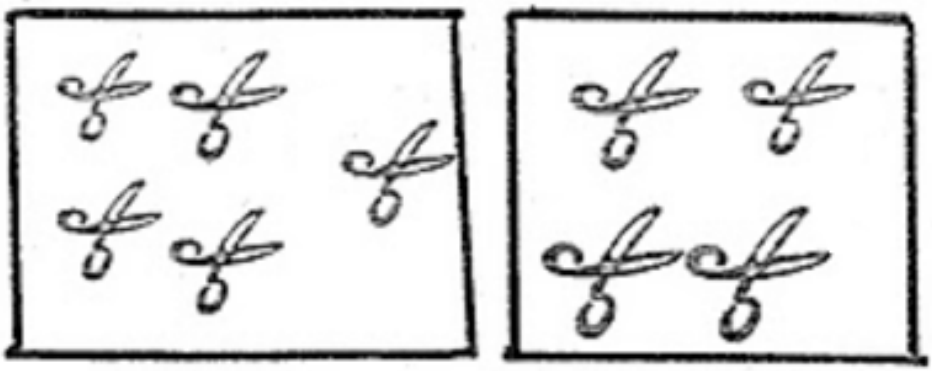

□ + □ = □

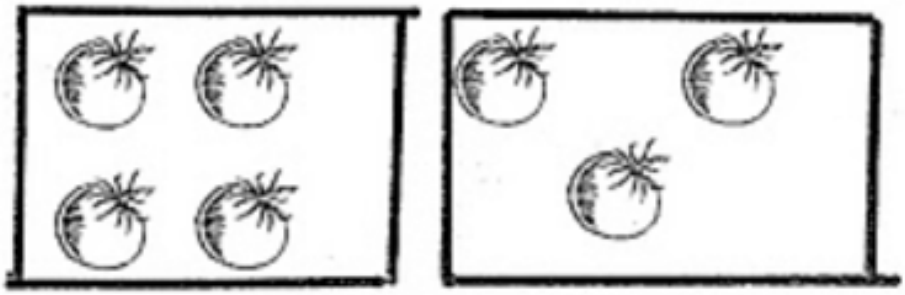

□ − □ = □

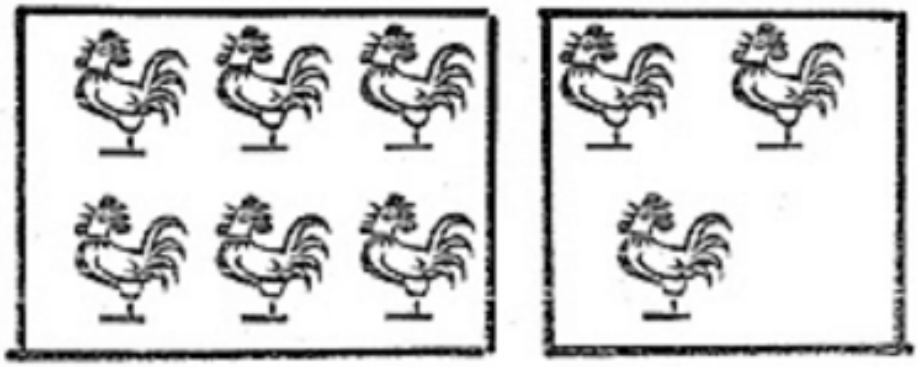

□ − □ = □